Year 1 Worksheet 10: Measurement

Question 1:

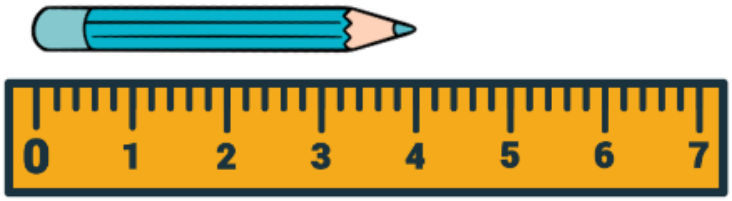

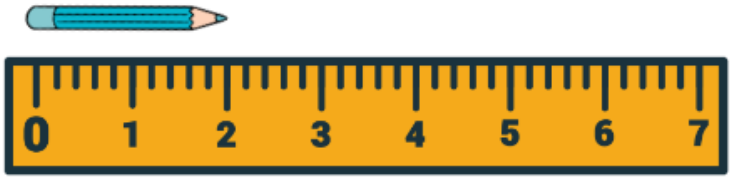

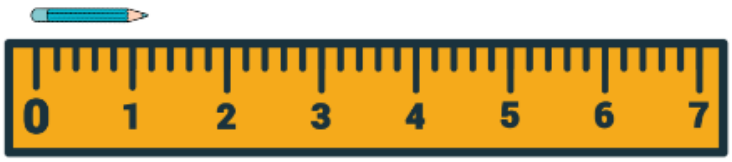

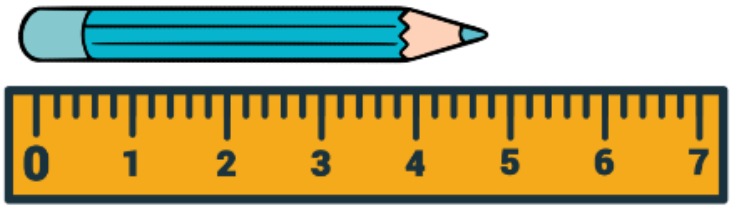

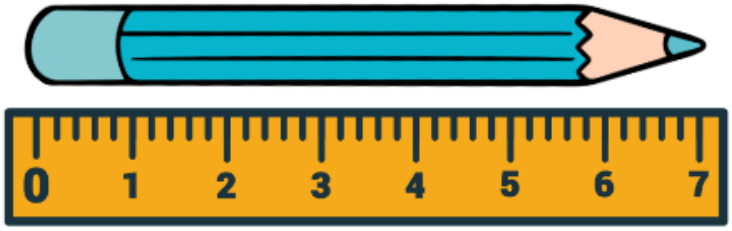

Measure the length of each pencil and write it in the box.

Question 2:

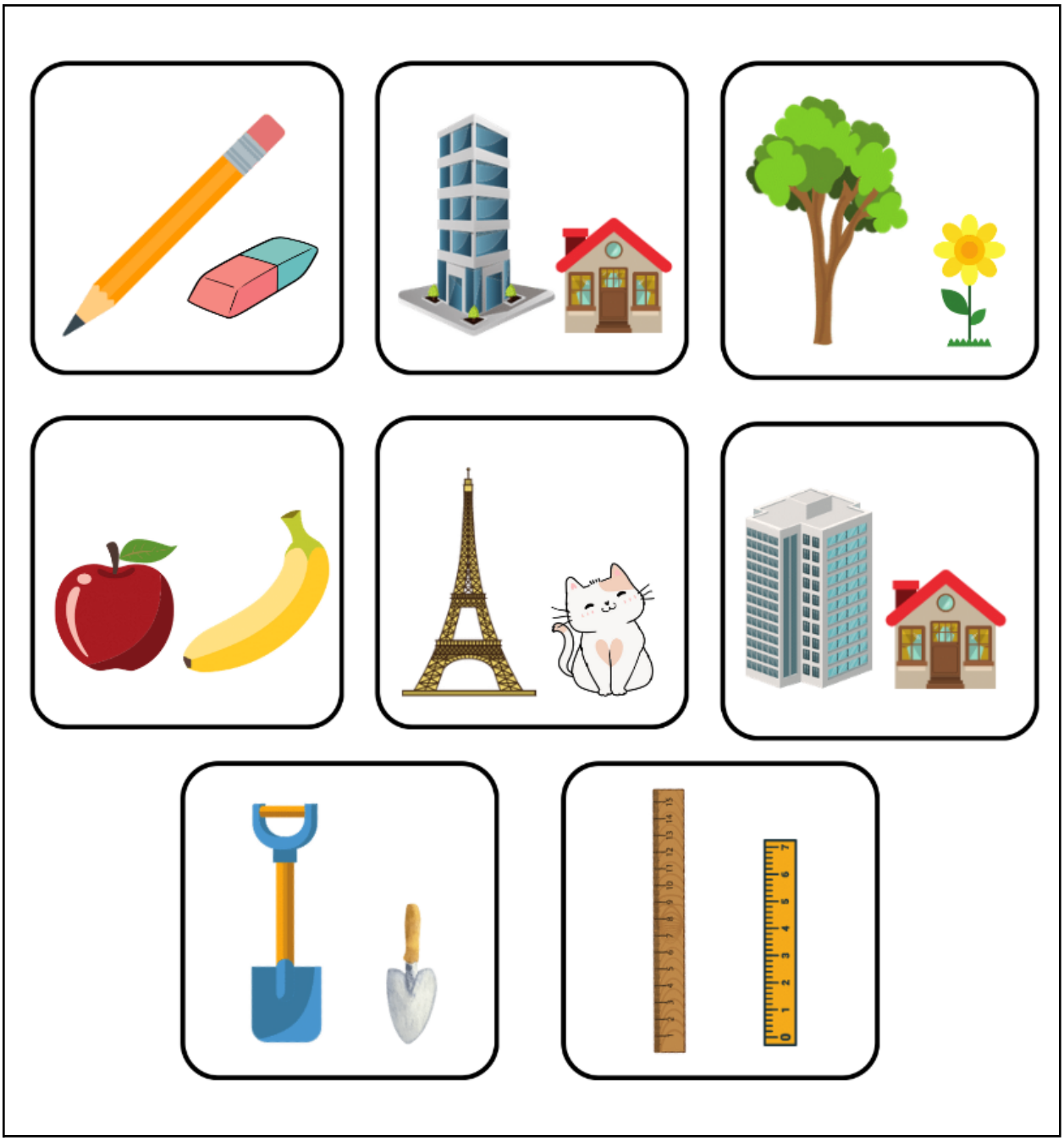

Observe the given sets of pictures.
Circle the one that is taller in each set.

Question 3:

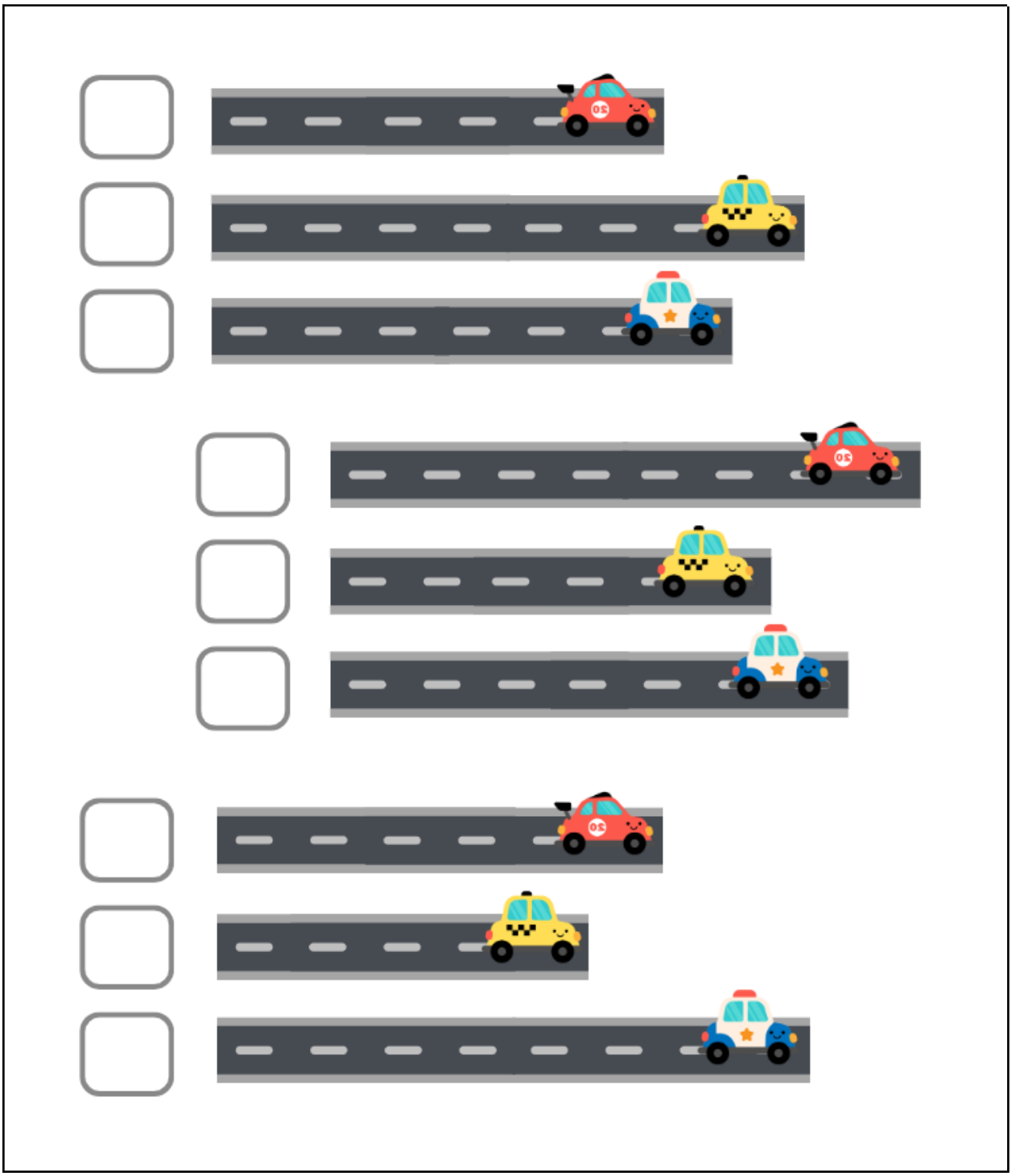

Which one is it? Number the following groups with 1, 2, and 3 to show which one is long, longer, and longest.

Question 4: Measure each object using paper clips.
Write the correct answer in the box.

1. 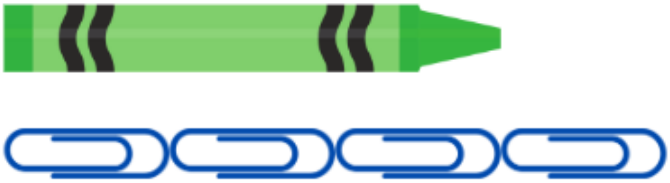 ☐ paper clips

2. 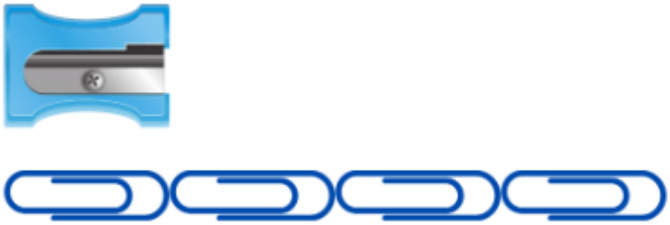 ☐ paper clip

3. 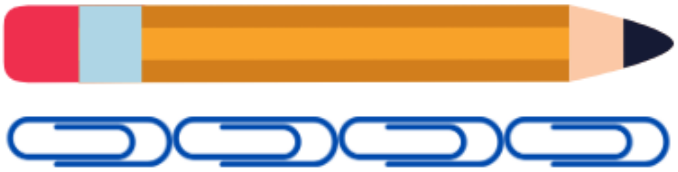 ☐ paper clips

4. 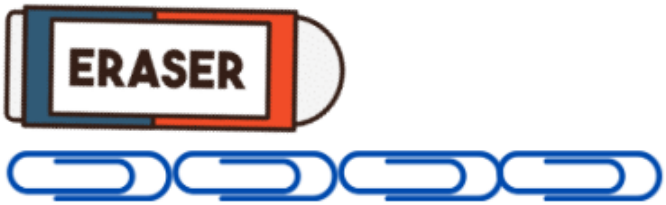

☐ paper clips

Personalised English & Math Tutoring

Redeem Free Assessment

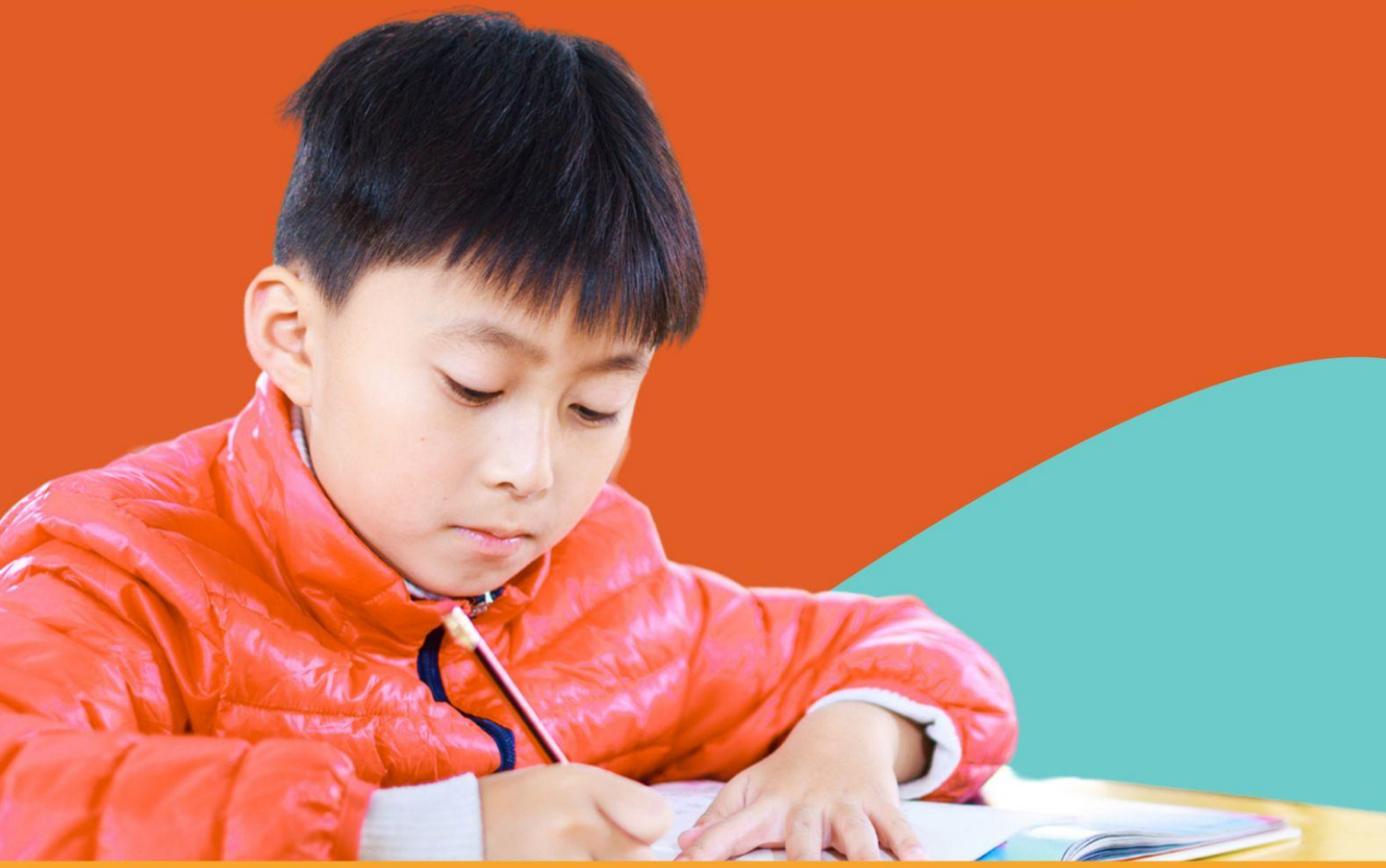

Answer Key

Question 1:

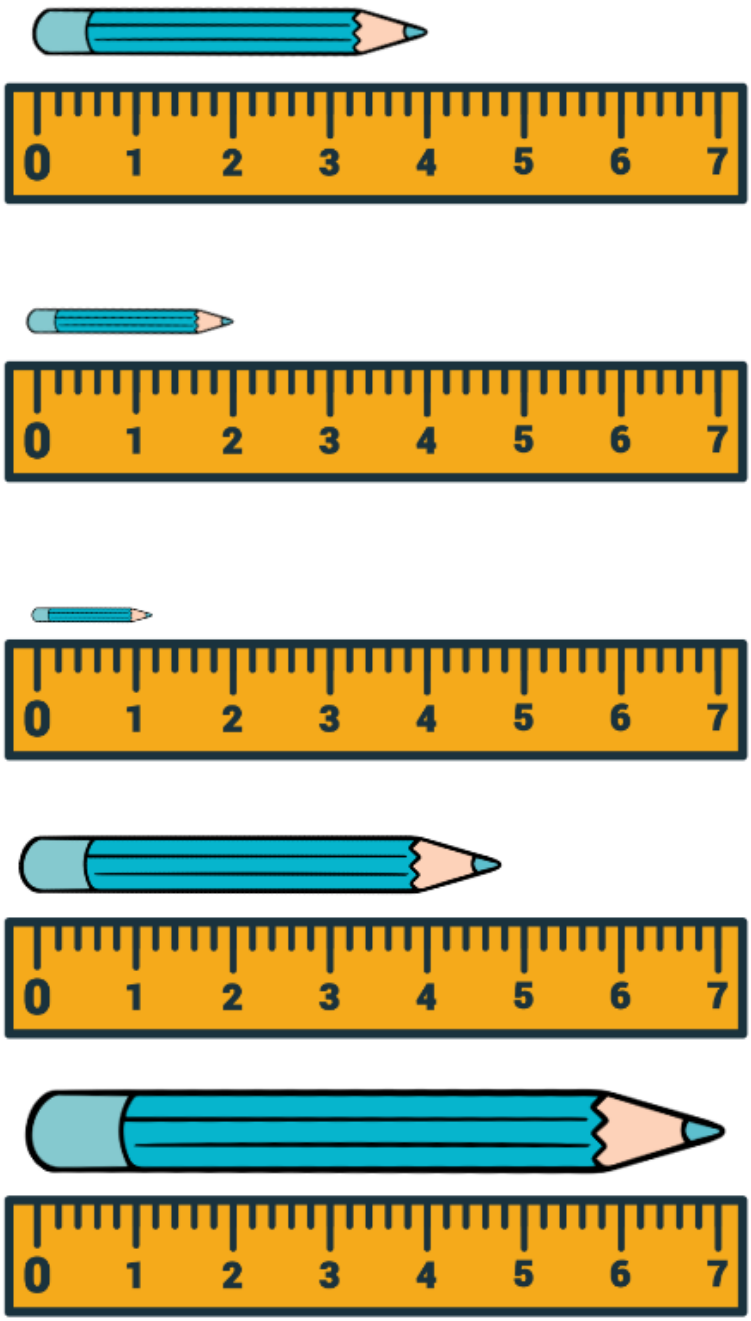

Measure the length of each pencil and write it in the box.

Question 2:

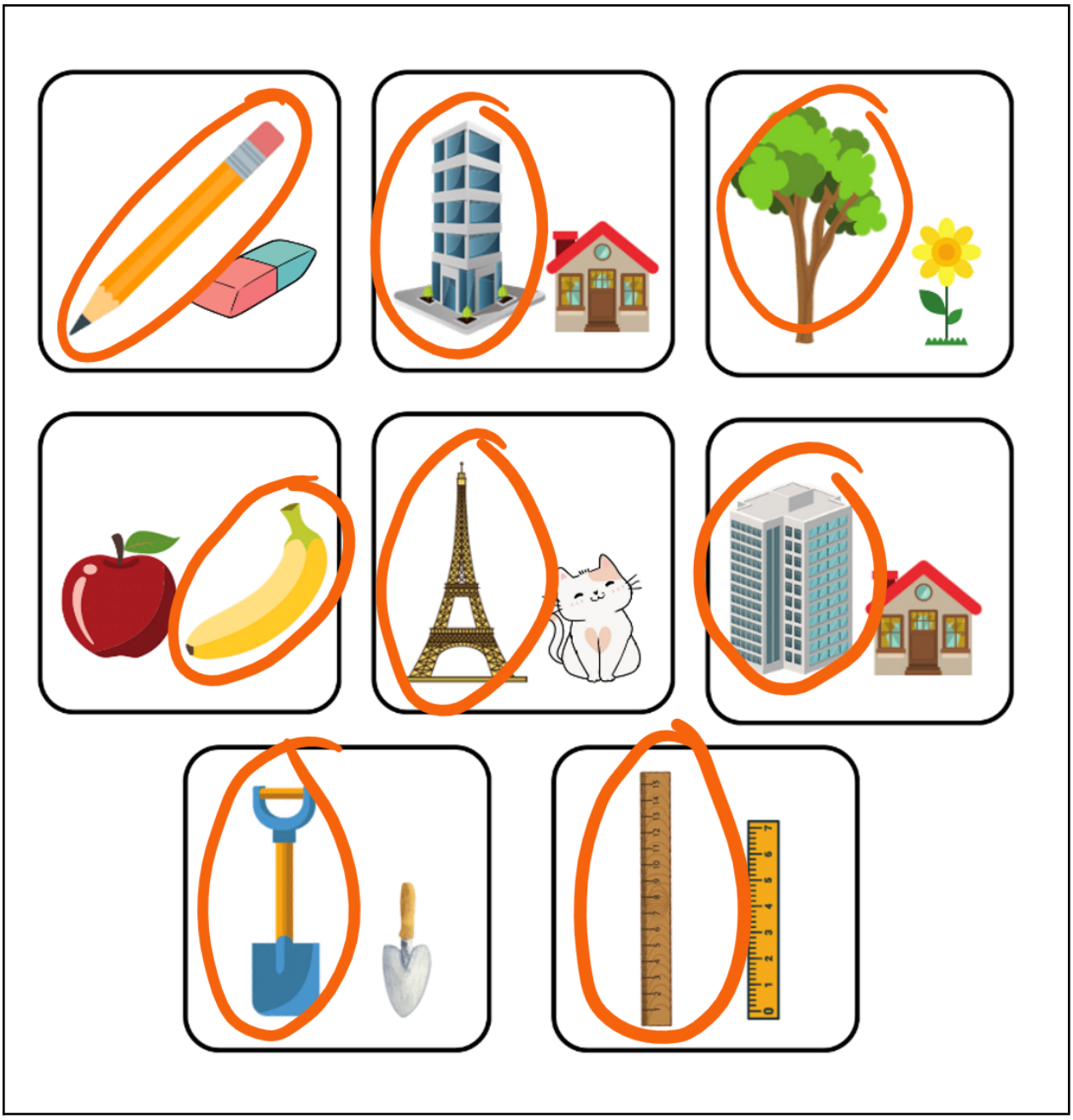

Observe the given sets of pictures.
Circle the one that is taller in each set.

Question 3:

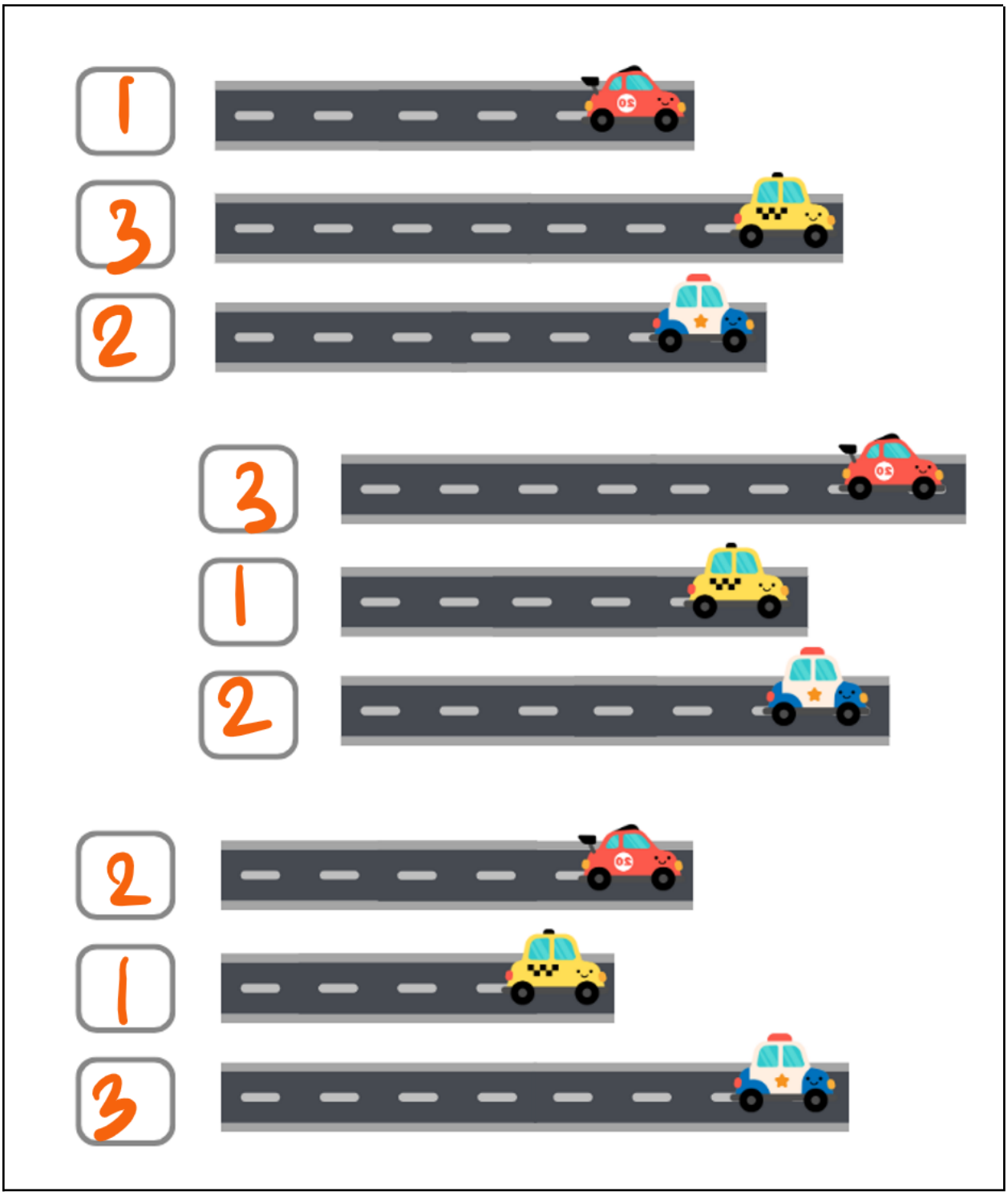

Which one is it? Number the following groups with 1, 2, and 3 to show which one is long, longer, and longest.

Question 4: Measure each object using paper clips. Write the correct answer in the box.

1. 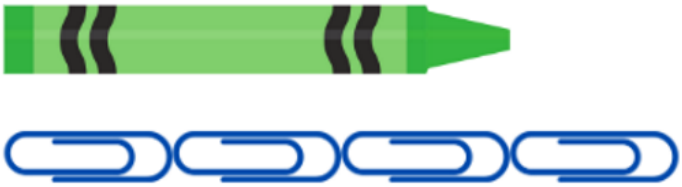

3 paper clips

2. 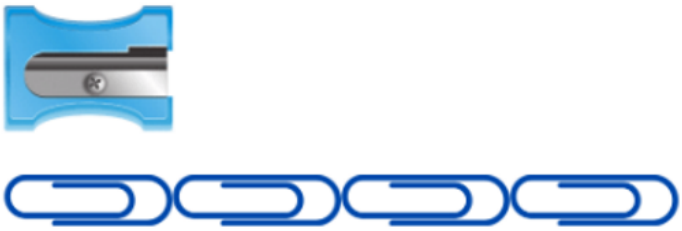

1 paper clip

3. 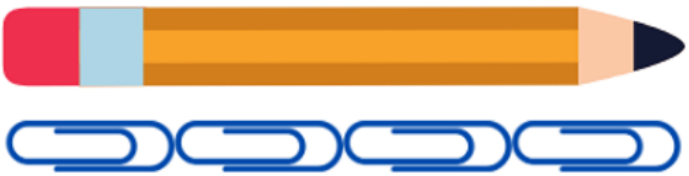

4 paper clips

4. 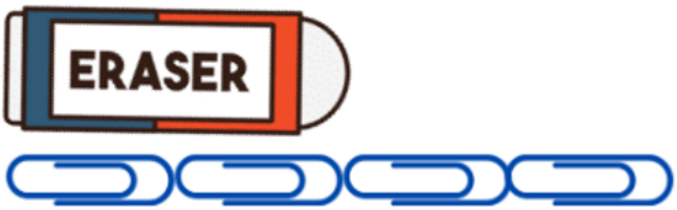

2 paper clips