Worksheet 7: Friends of Ten

Question 1:

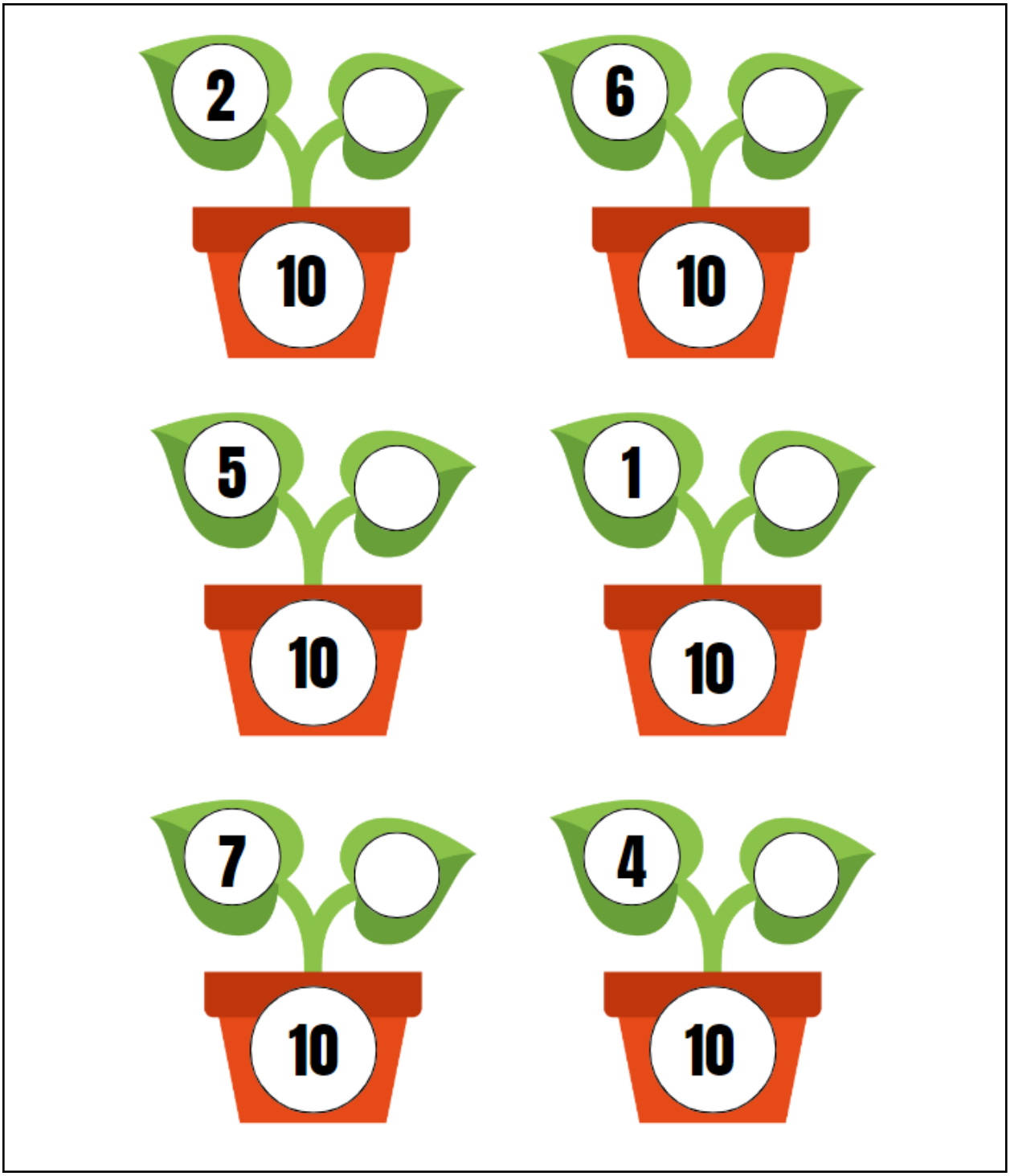

Write the missing number to make 10.

Question 2:

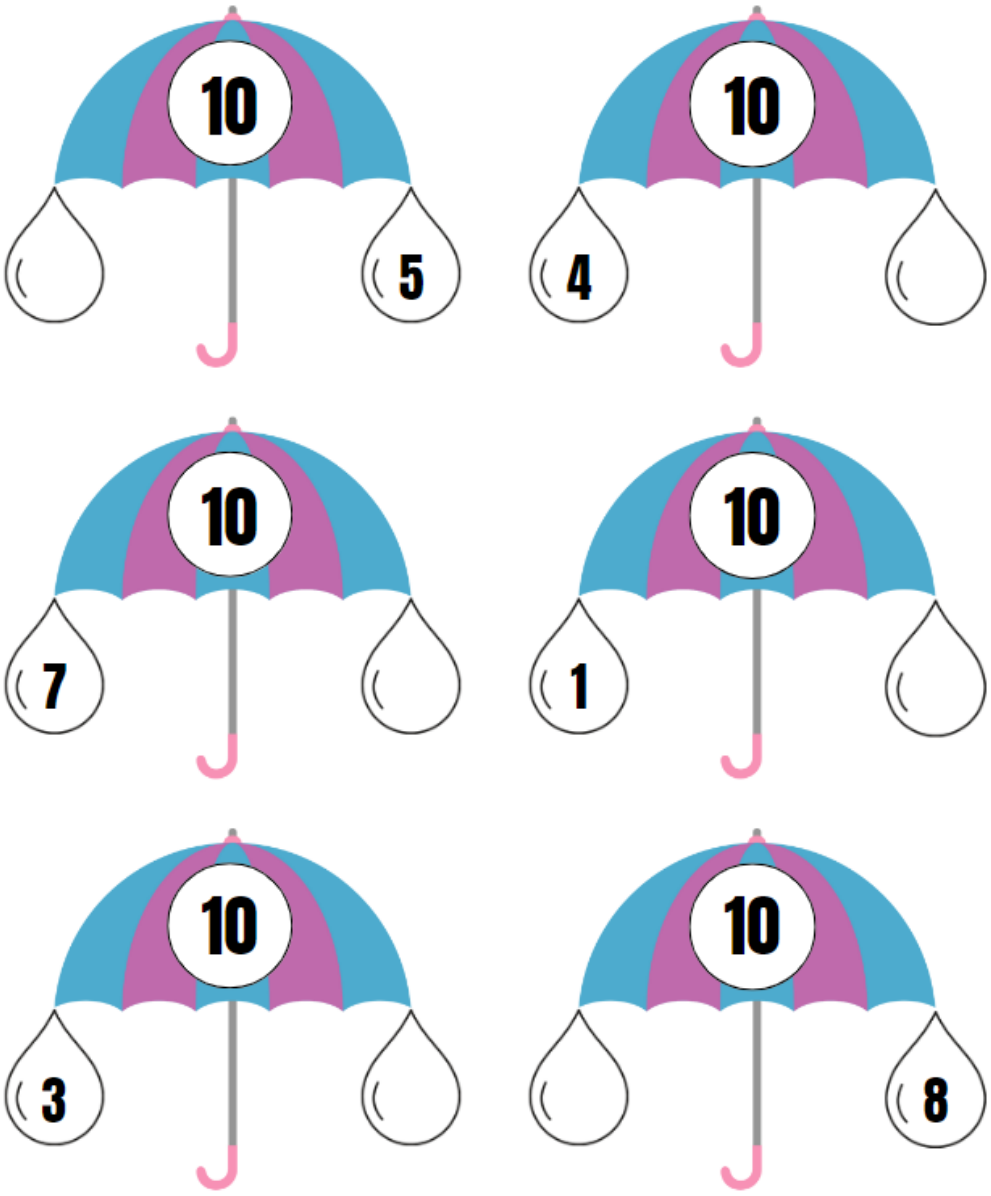

Write the missing number to make 10.

Question 3: Complete the problems to show facts of 10.

8 + ☐ = 10	0 + ☐ = 10
☐ + 6 = 10	☐ + 9 = 10
2 + ☐ = 10	7 + ☐ = 10
☐ + 4 = 10	☐ + 5 = 10
10 + ☐ = 10	3 + ☐ = 10
☐ + 5 = 10	☐ + 1 = 10

Personalised English & Math Tutoring

Redeem Free Assessment

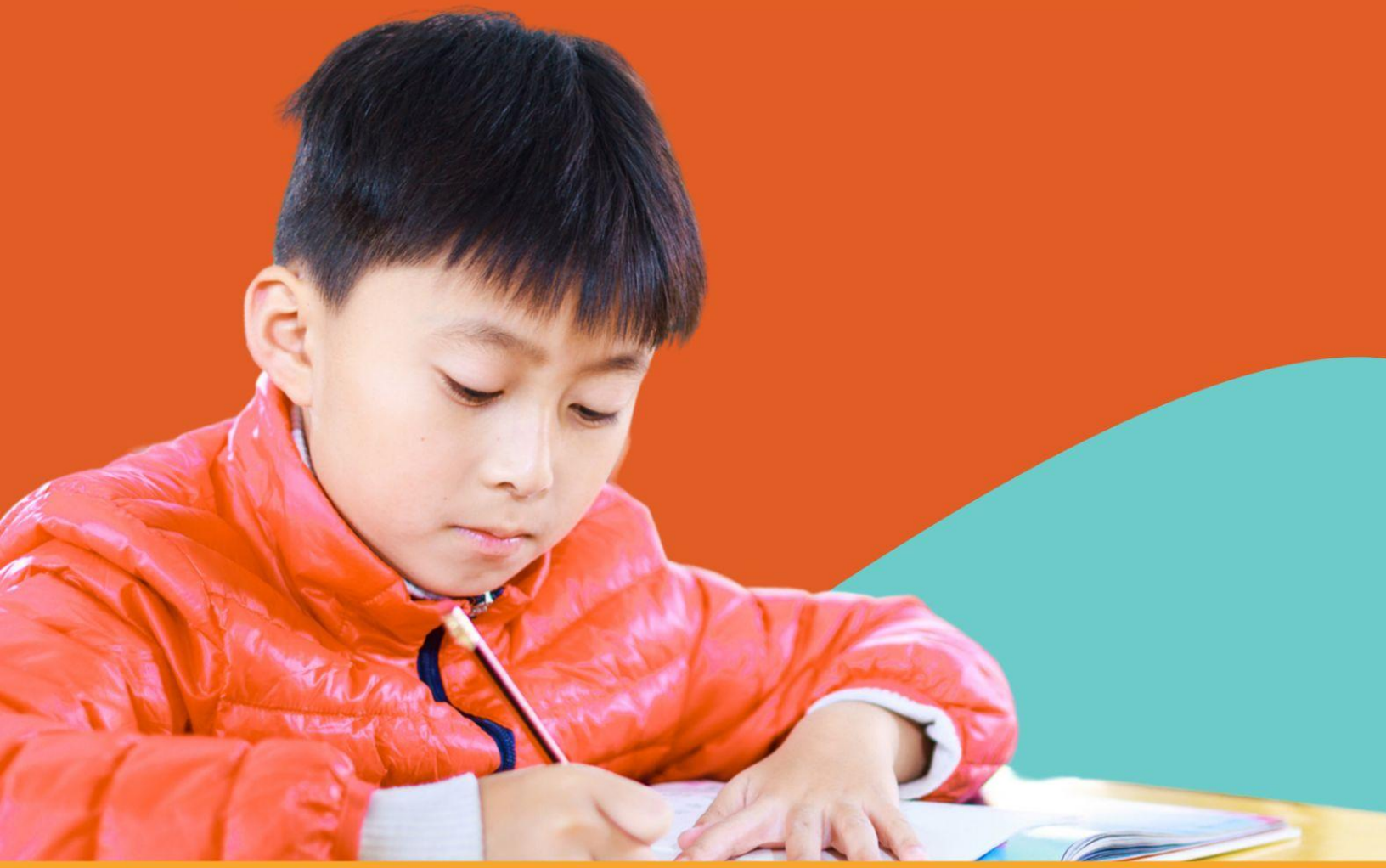

Answer Key

Question 1:

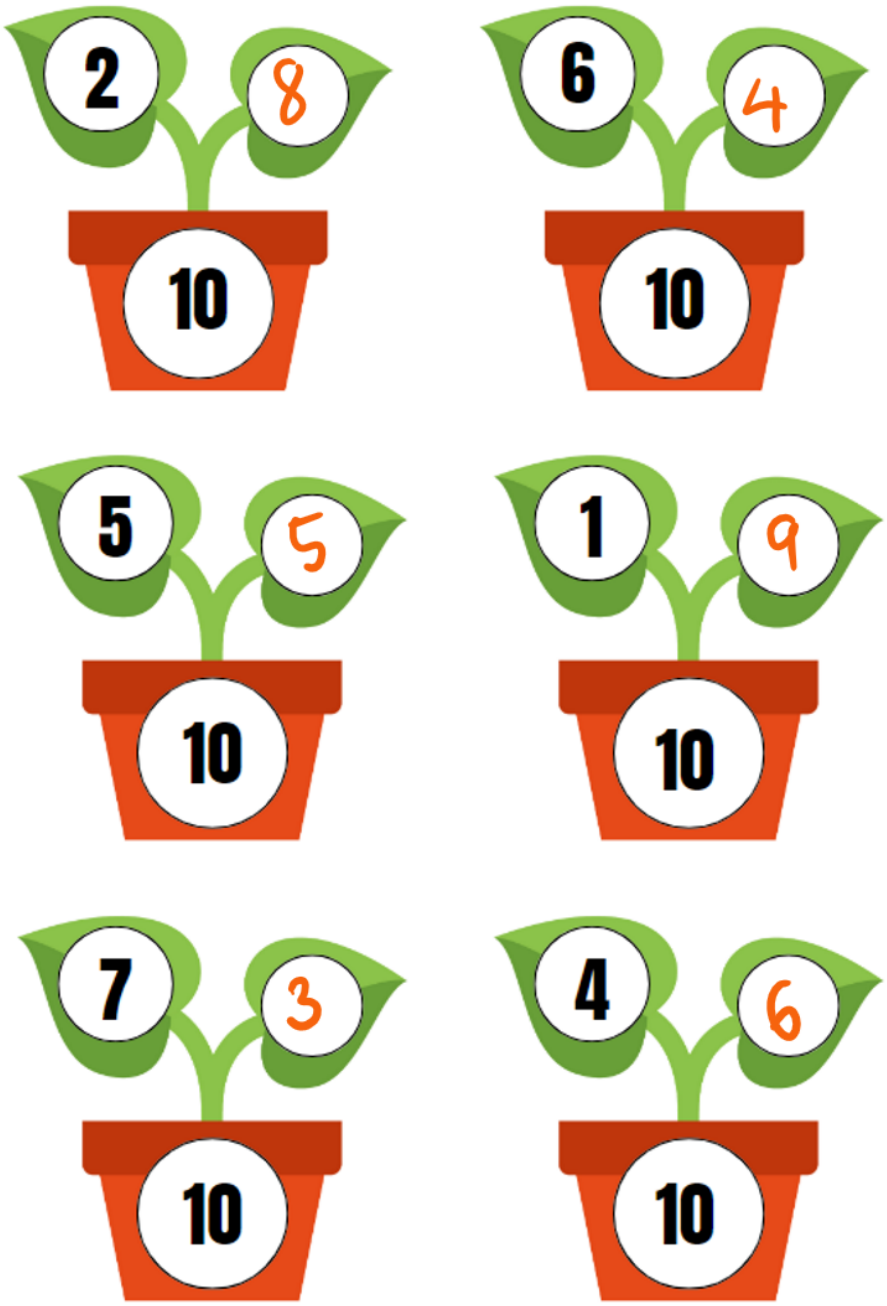

Question 2:

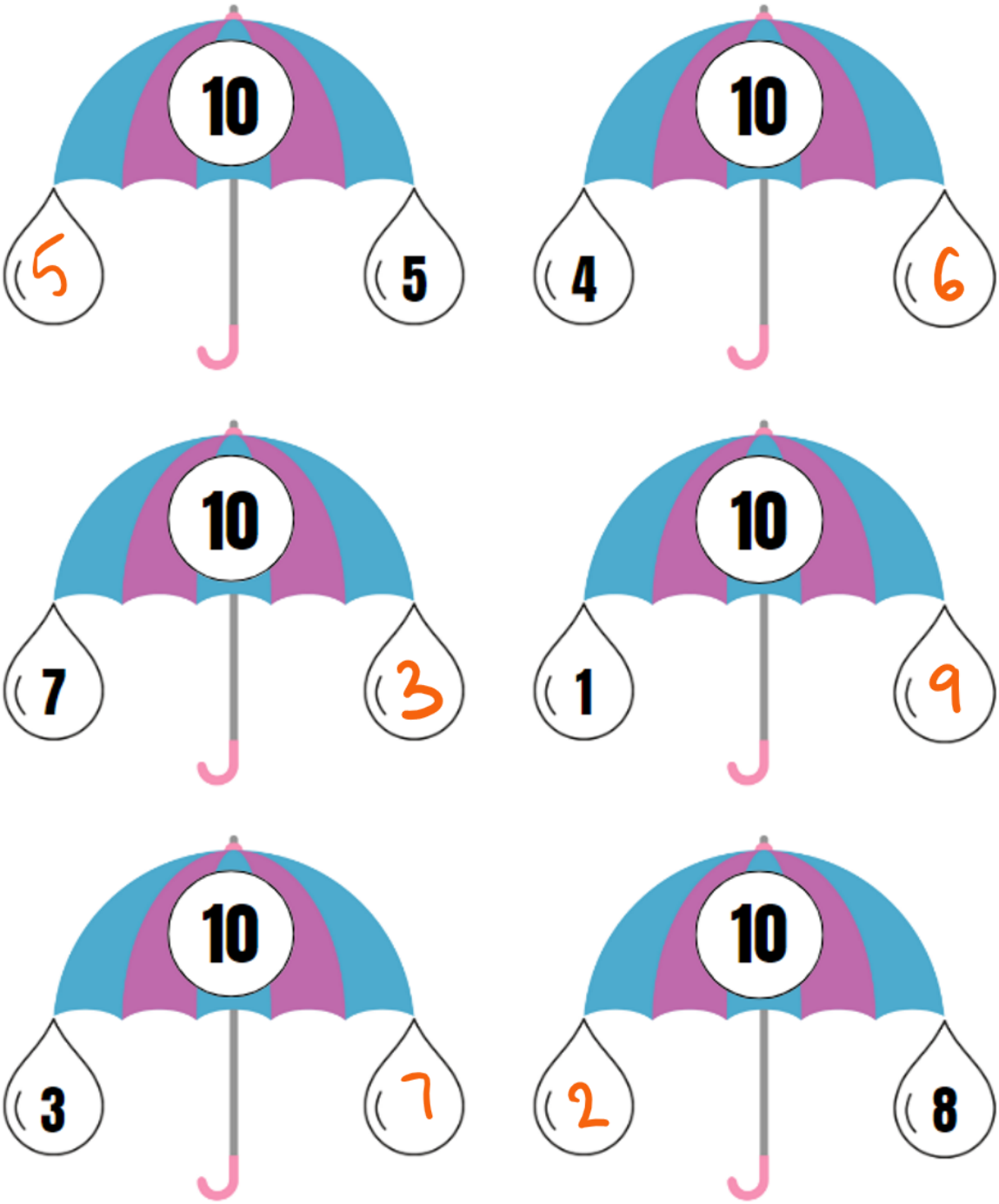

Question 3:

8 + 2 = 10	0 + 10 = 10
4 + 6 = 10	1 + 9 = 10
2 + 8 = 10	7 + 3 = 10
6 + 4 = 10	5 + 5 = 10
10 + 0 = 10	3 + 7 = 10
5 + 5 = 10	9 + 1 = 10