Worksheet 6: Missing Numbers

Question 1:

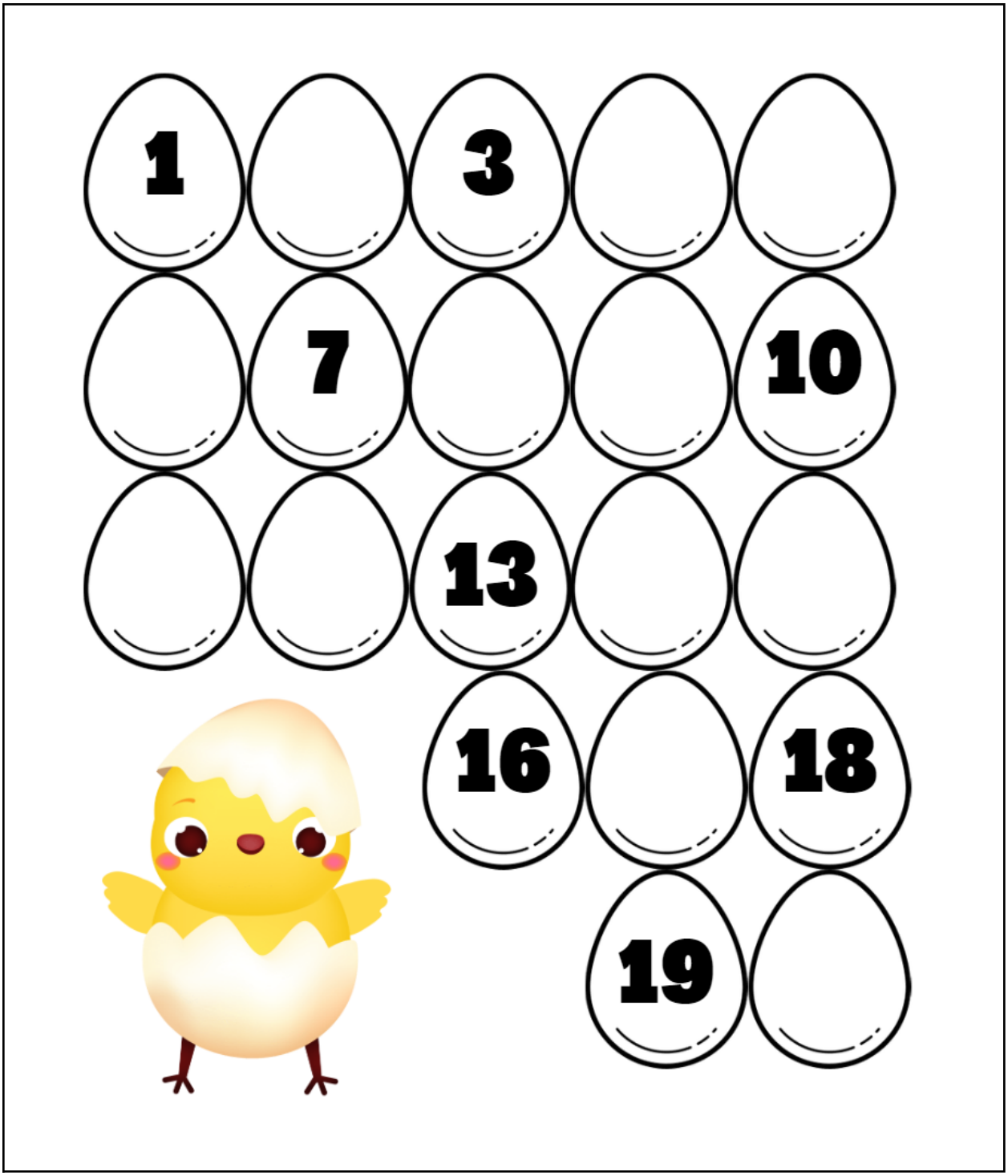

Write the missing number on the empty eggs.

Question 2:

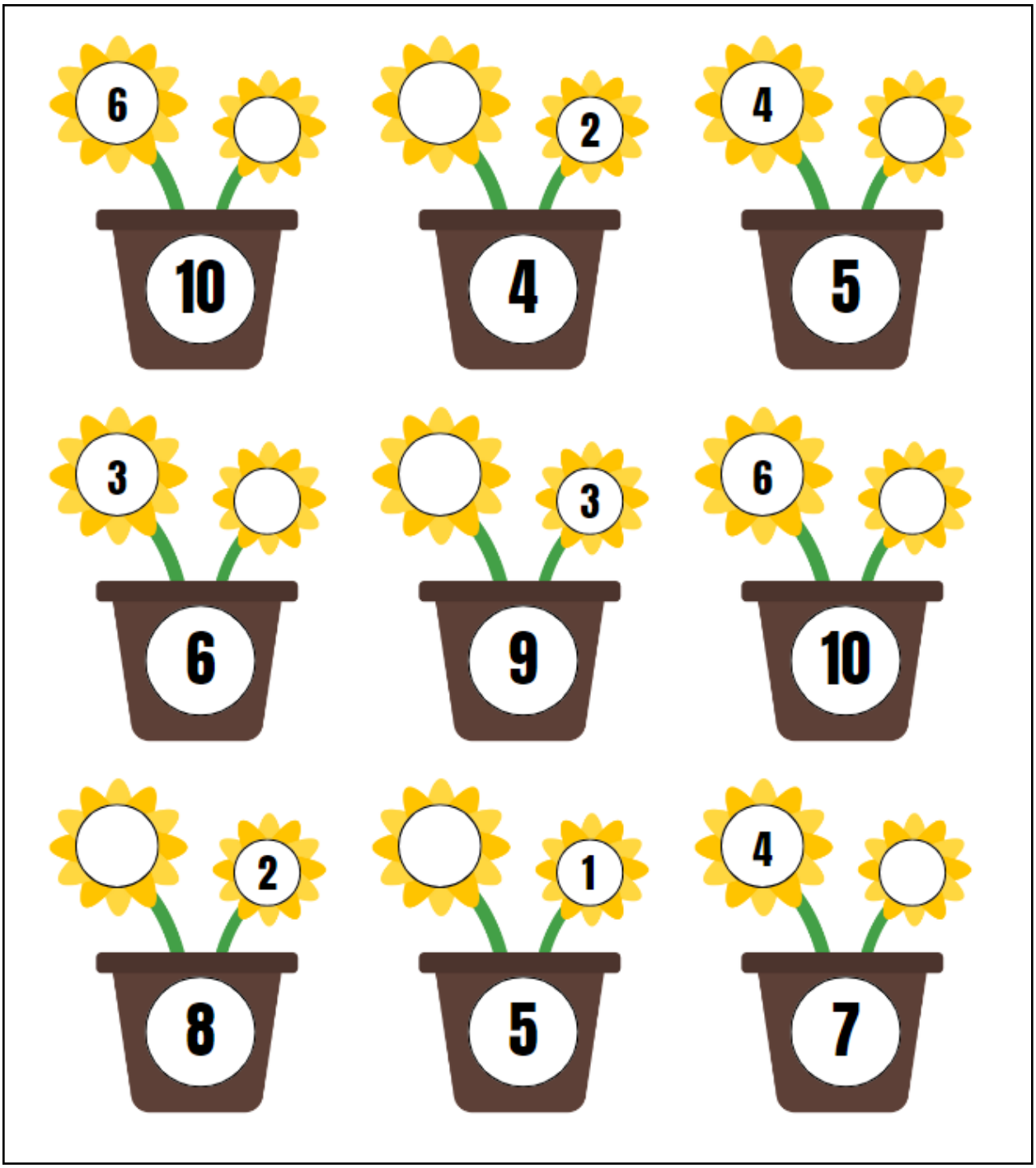

Write the missing number to make the number bond.

Question 3:

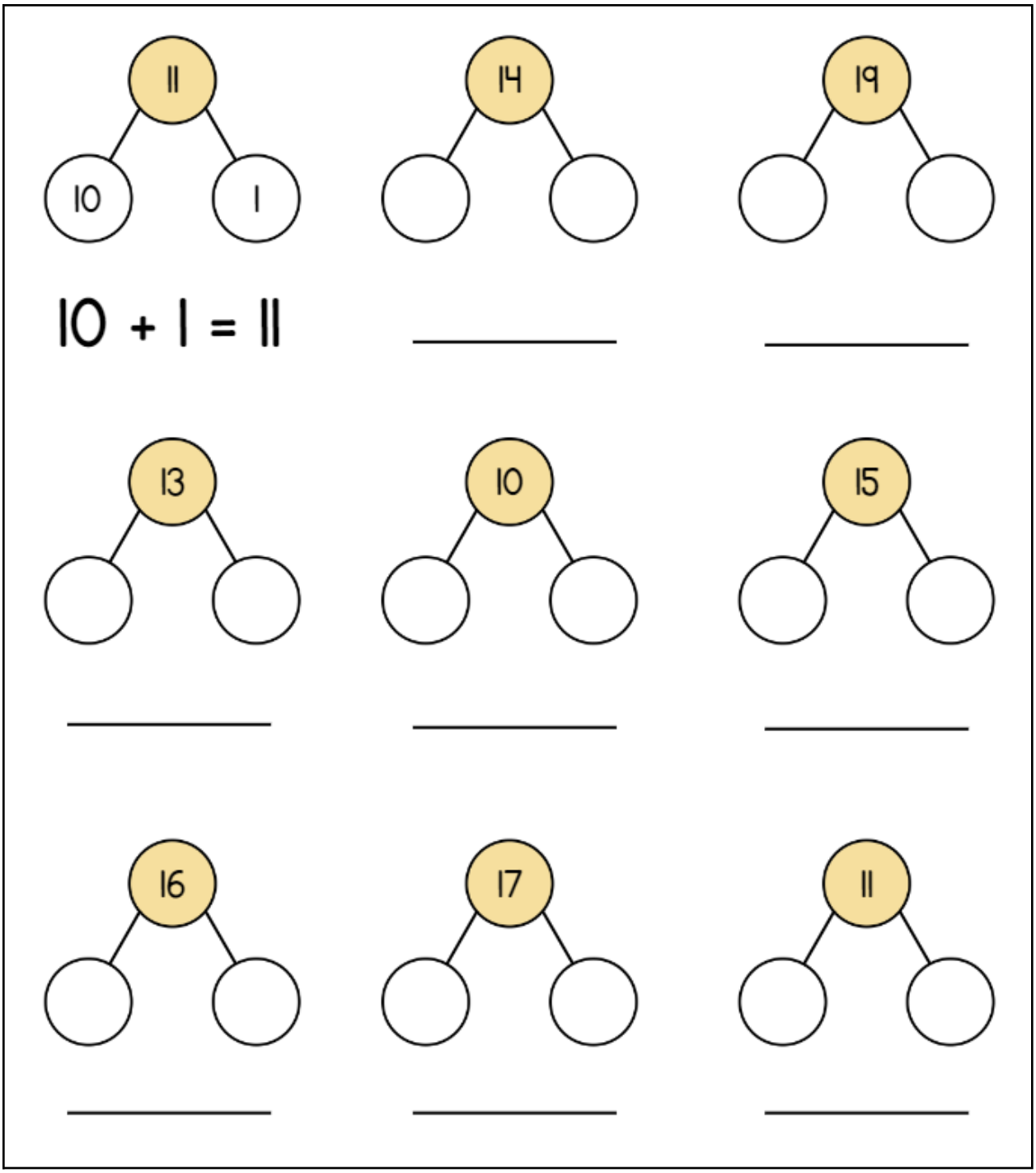

Write the missing number then write the additional sentence **starting at 10**.

Question 4:

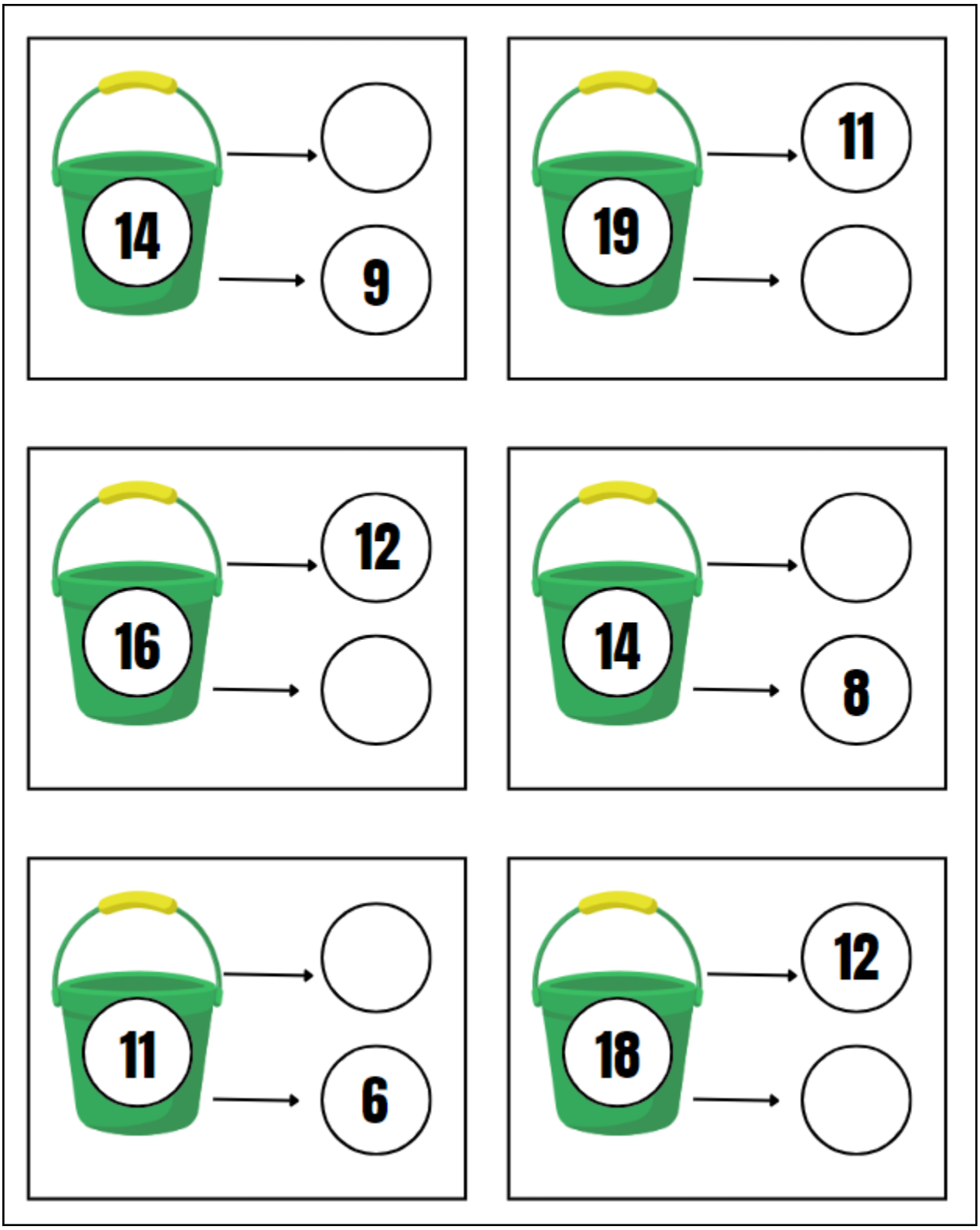

Write the missing number to make the number bond.

Personalised English & Math Tutoring

Redeem Free Assessment

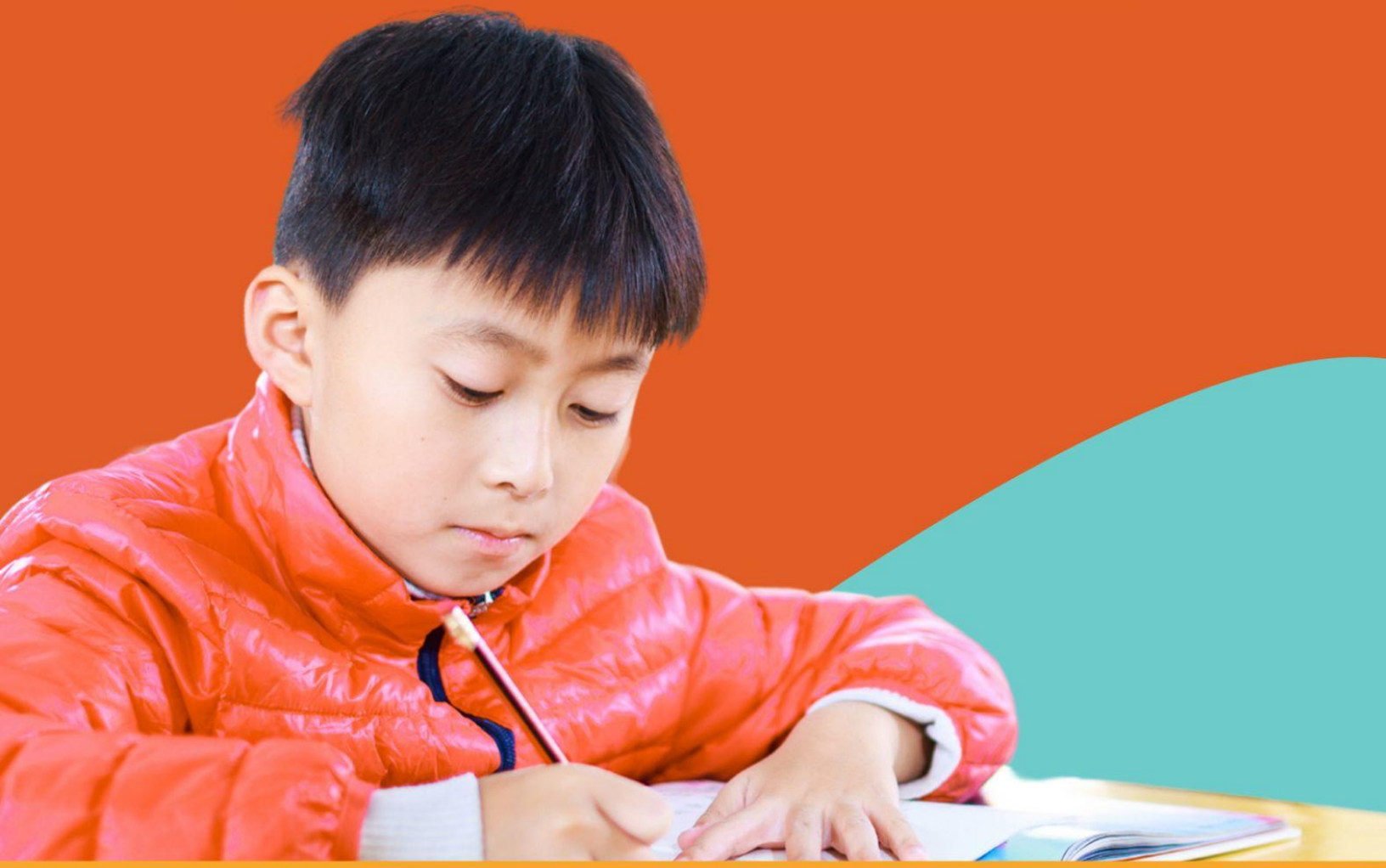

Answer Key

Question 1:

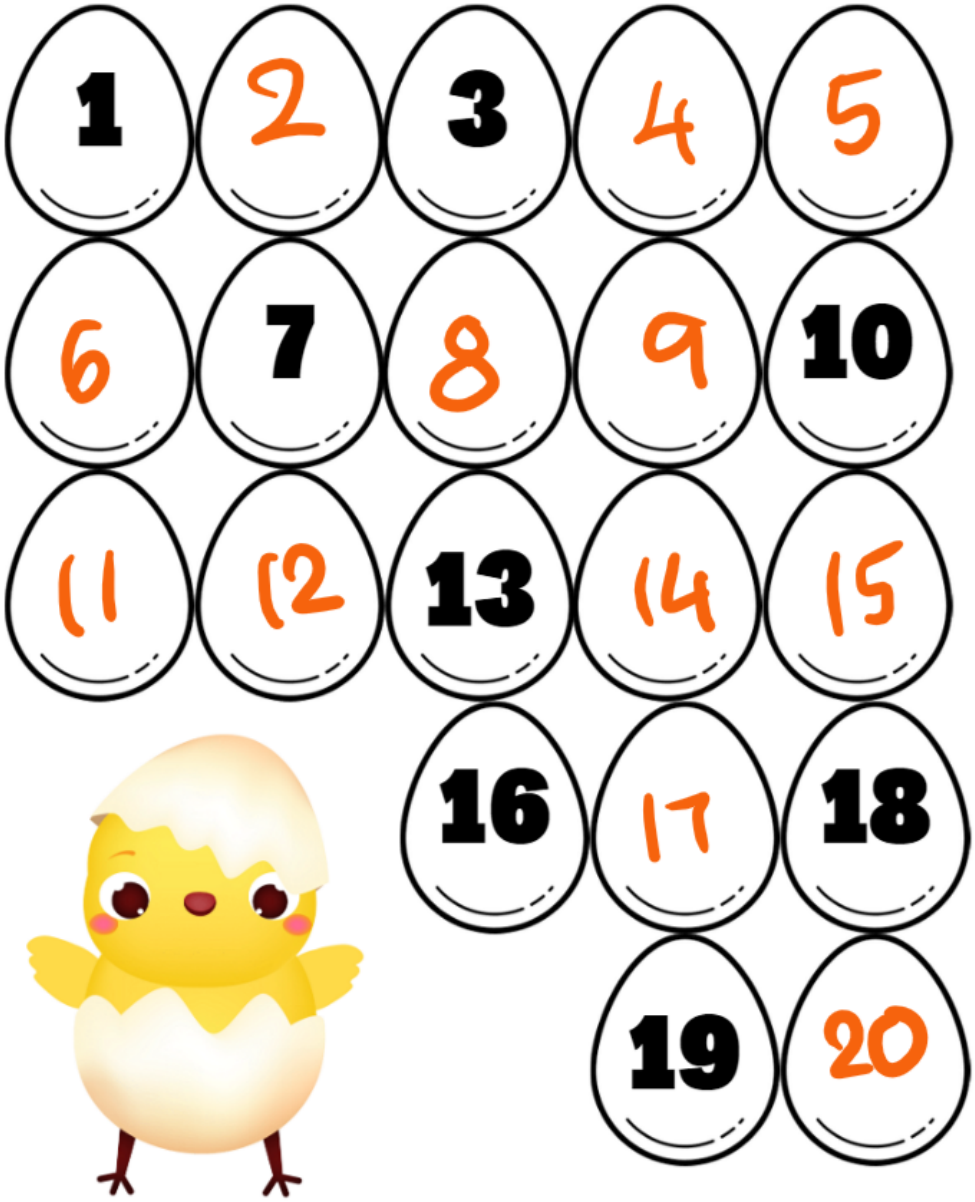

Question 2:

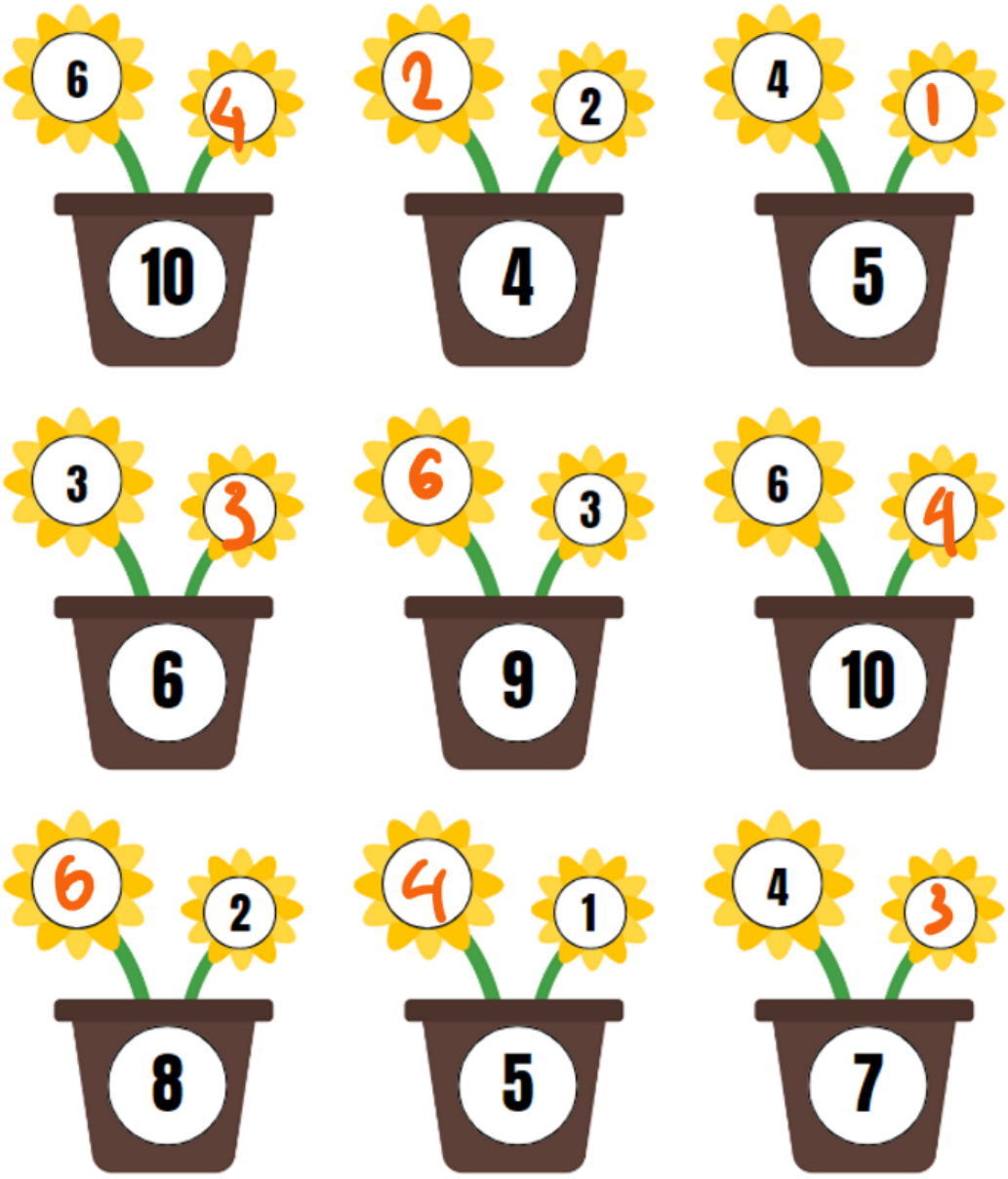

Question 3:

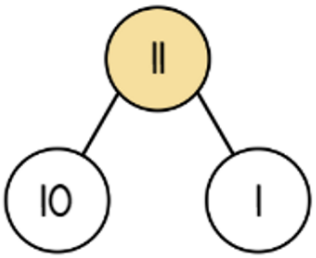

10 + 1 = 11

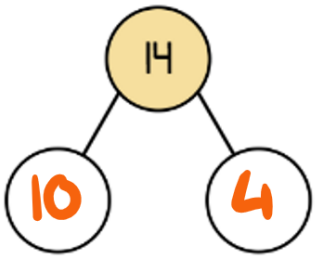

10+4=14

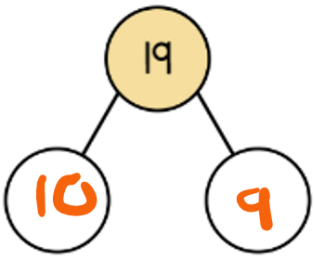

10+9=19

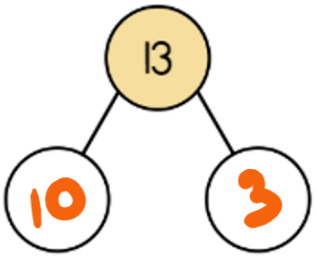

10+3=13

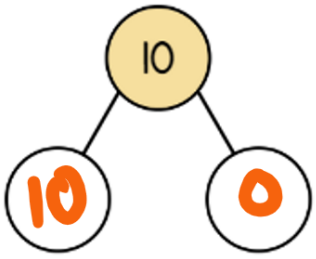

10+0=10

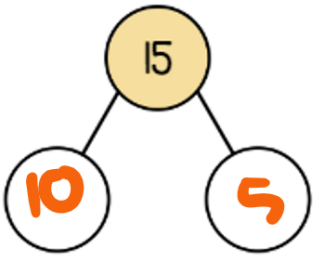

10+5=15

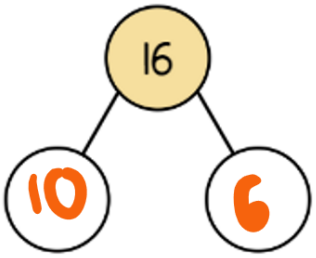

10+6=16

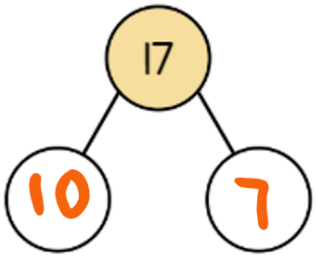

10+7=17

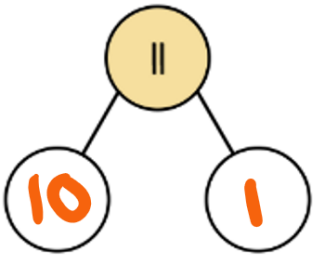

10+1=11

Question 4:

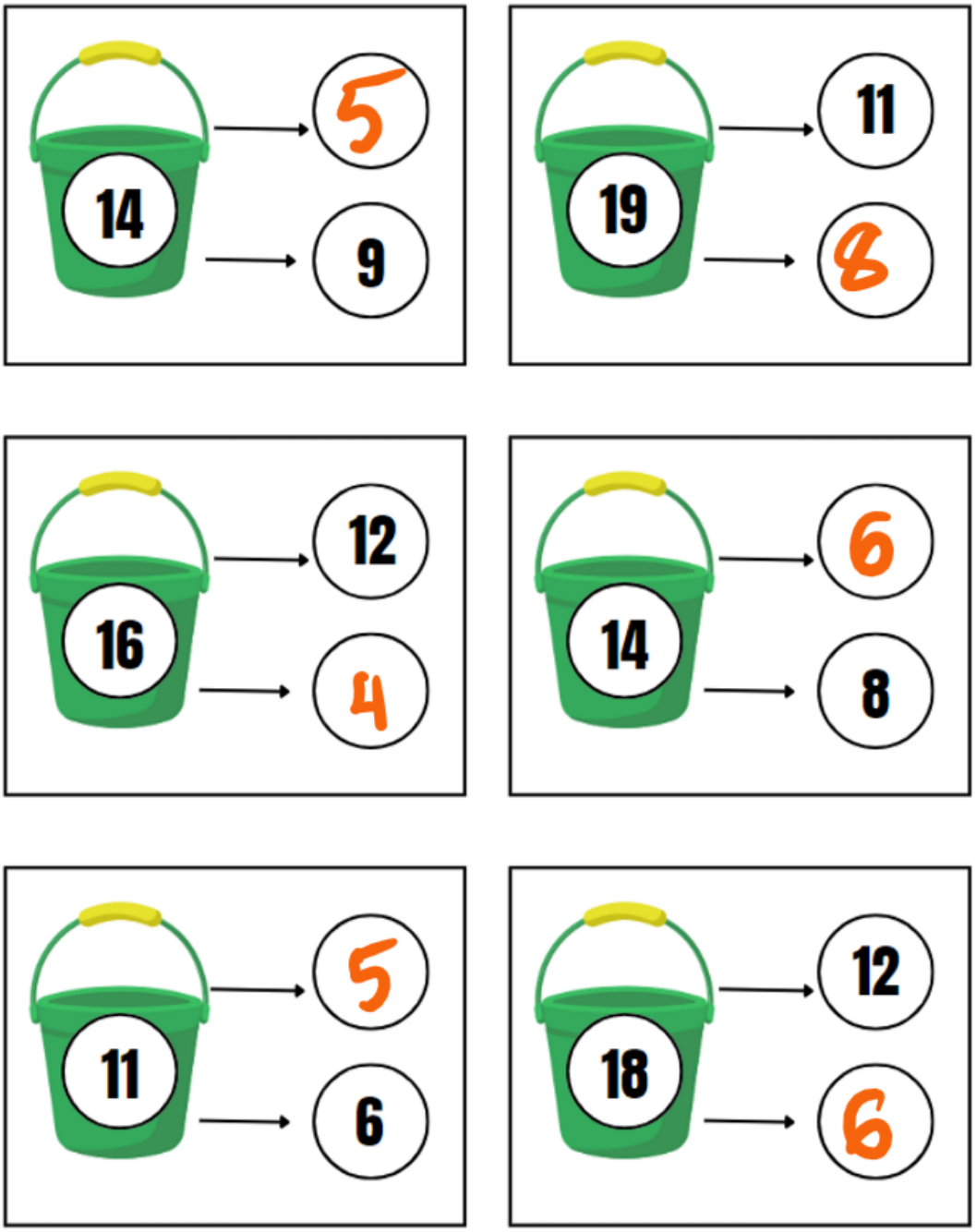